1.

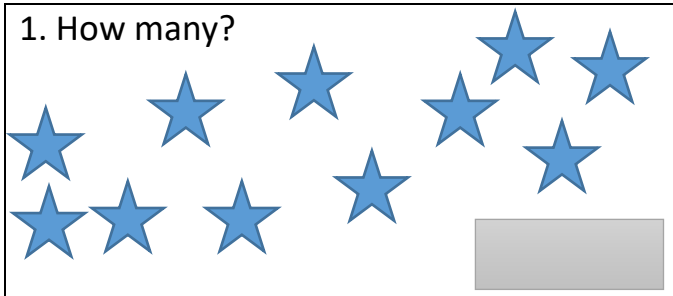

How many?

2. How many tens are in 65?

3.

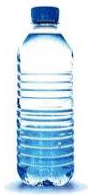

What would the water in this bottle be measured in?

kilograms

litres

metres

4.

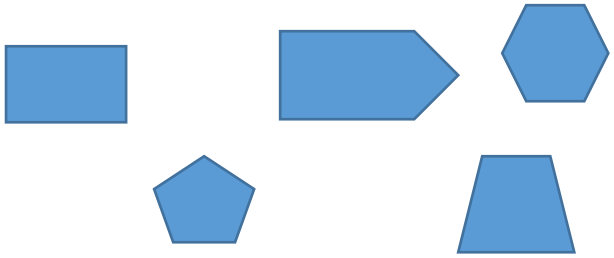

Tick the hexagon.

5.

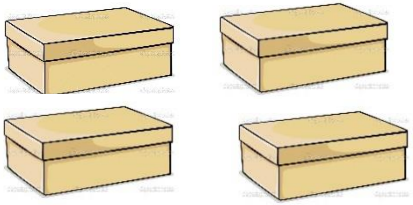

Sarah puts 2 shoes into each of these boxes.
How many shoes will there be altogether?

6. Complete the table.

words	digits
five	5
twenty seven	
	32
fifteen	

7.

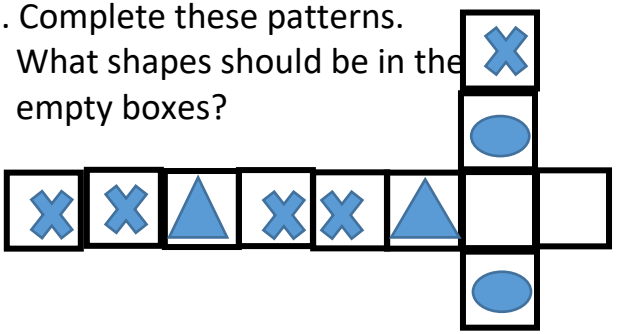

Complete these patterns.
What shapes should be in the empty boxes?

8.

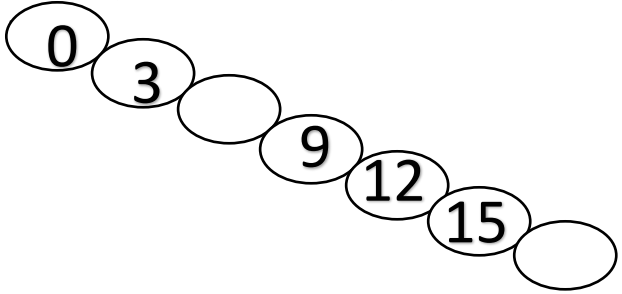

Complete the number patter

9. Two of the numbers are in the wrong place.
Tick them (✓)

Odd	Even
21 65 37 12 49	22 16 34 43

10.

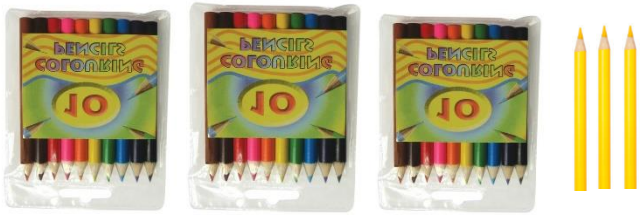

How many pencils does Fred have?

11.

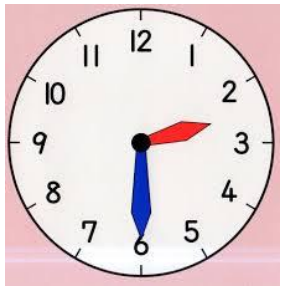

What time is it?

quarter past

half past 2

half past 6

12.

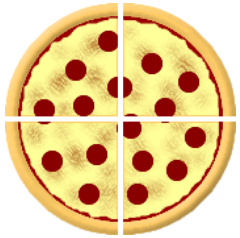

This is Sara's pizza.

She eats half of it.

How many pieces has she eaten?

pieces